Geometrie – Formen und Körper

Benenne die geometrischen Formen und Körper!

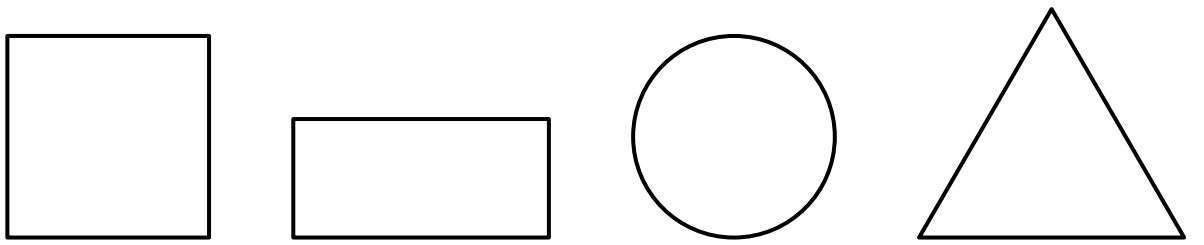

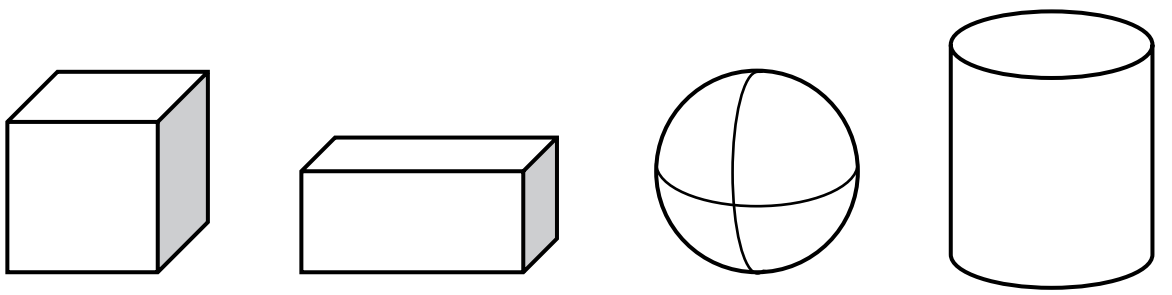

Erkenne die Formen und Körper und trage die richtige Nummer in das Kästchen ein!

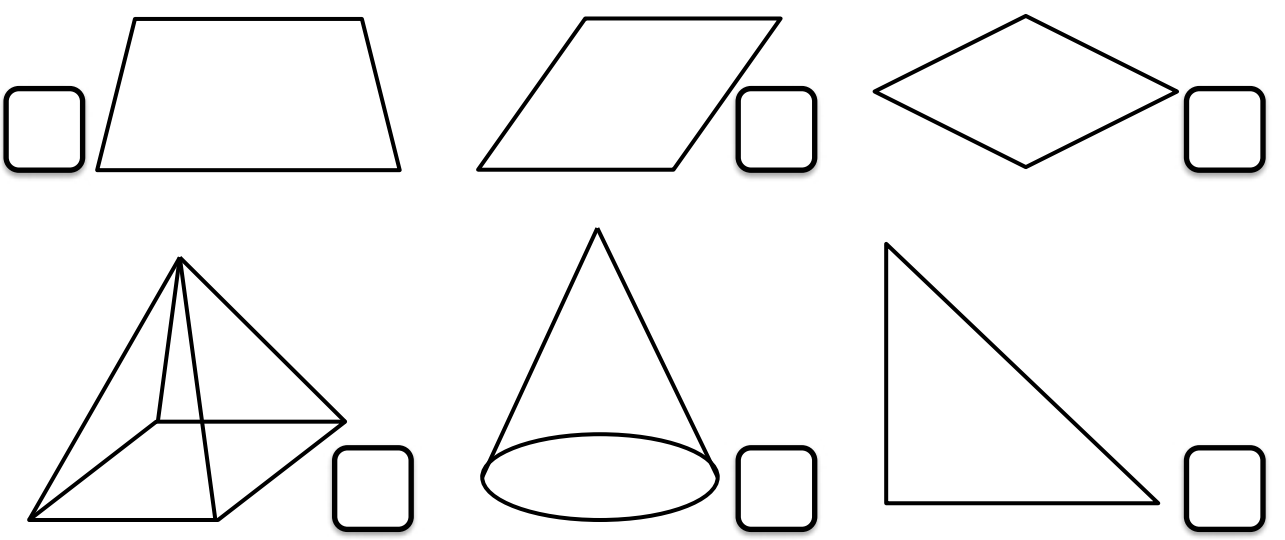

1	Kegel	2	Trapez	3	Pyramide
4	Raute	5	Parallelogramm	6	Rechtwinkliges Dreieck